Science 8

Cell Theory I - 3 Practice Test

Name:
Date:
Block:

This practice test is designed to help you determine what concepts you DO know and more importantly what concepts you DO NOT know!

Go through the practice test THREE times:
(1) On your own (2) With your notes (3) With another student

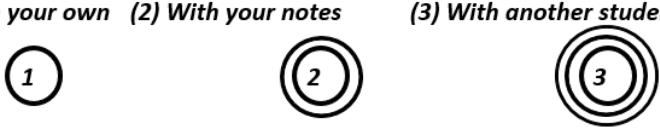

Each time, if you cannot answer a question, draw a circle around it to identify that you should review this concept when preparing for the test.

1. List the 7 characteristics of living things.

2. An explorer from another galaxy has arrived on Earth and believes cars are living things.
   a. Which characteristic(s) of a living thing would a car show?

   b. How would you explain that a car is not a living thing?

3. The coarse focus knob on a microscope should be used with which objective lens(es)?

4. A slide on the microscope is moved toward you. In which direction does the object you are viewing through the eyepiece move?

5.

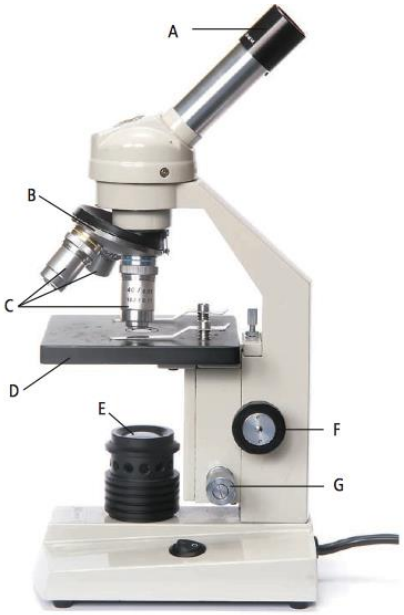

Label the parts of the microscope below.

6. Animal cell vs. plant cell.
   a. Which two organelles do plants have that animals do not?

   b. What are their functions?

7. Which organelle stores food and waste?

8.

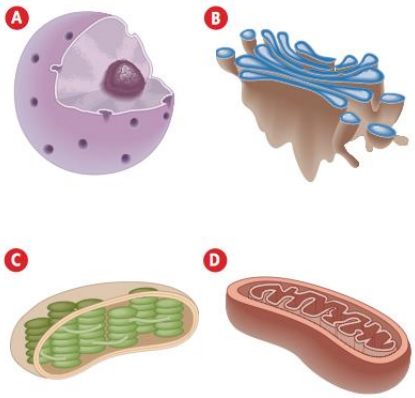

Identify each cell structure below and write its function.

	Structure	Function
A		
B		
C		
D		

9. Animal cells do not have chloroplasts. Explain why.

10. Compare and contrast the processes of cellular respiration and photosynthesis.

11.

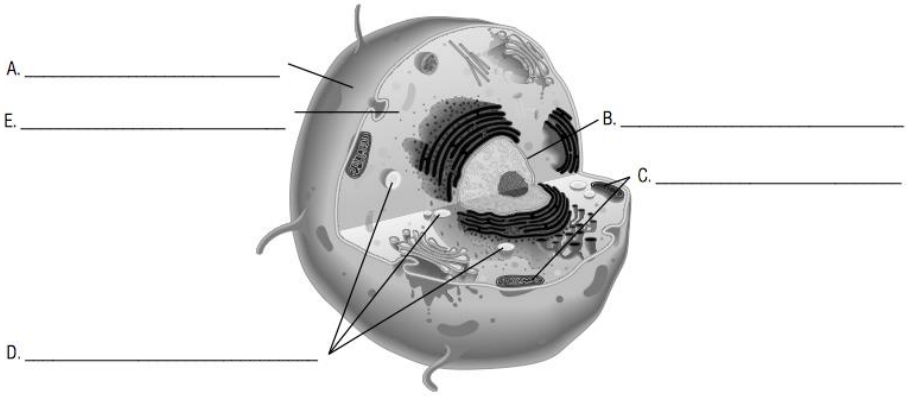

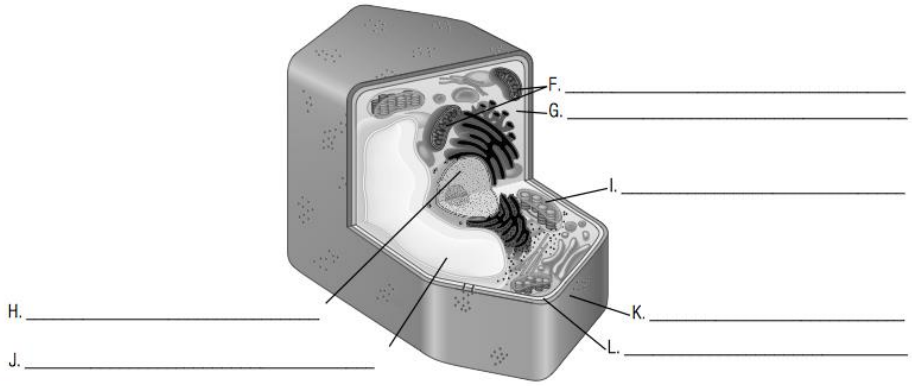

Identify the follow cells as either a plant or animal cell and then label the organelles.

12. What is the difference between a prokaryotic and eukaryotic cell? Give an example of each.