Science 9

Matter Cycles

Name: Key
Date:
Block:

Instructions:
In the following diagram, represent how matter flows for each of the four major matter cycles: water, carbon, nitrogen, and phosphorus. Draw and label arrows with key terms to indicate how matter flows between each sphere and how each sphere interacts with each other. Be sure to colour code each of the matter cycles, and use all of the terms from the word bank.

WATER CYCLE

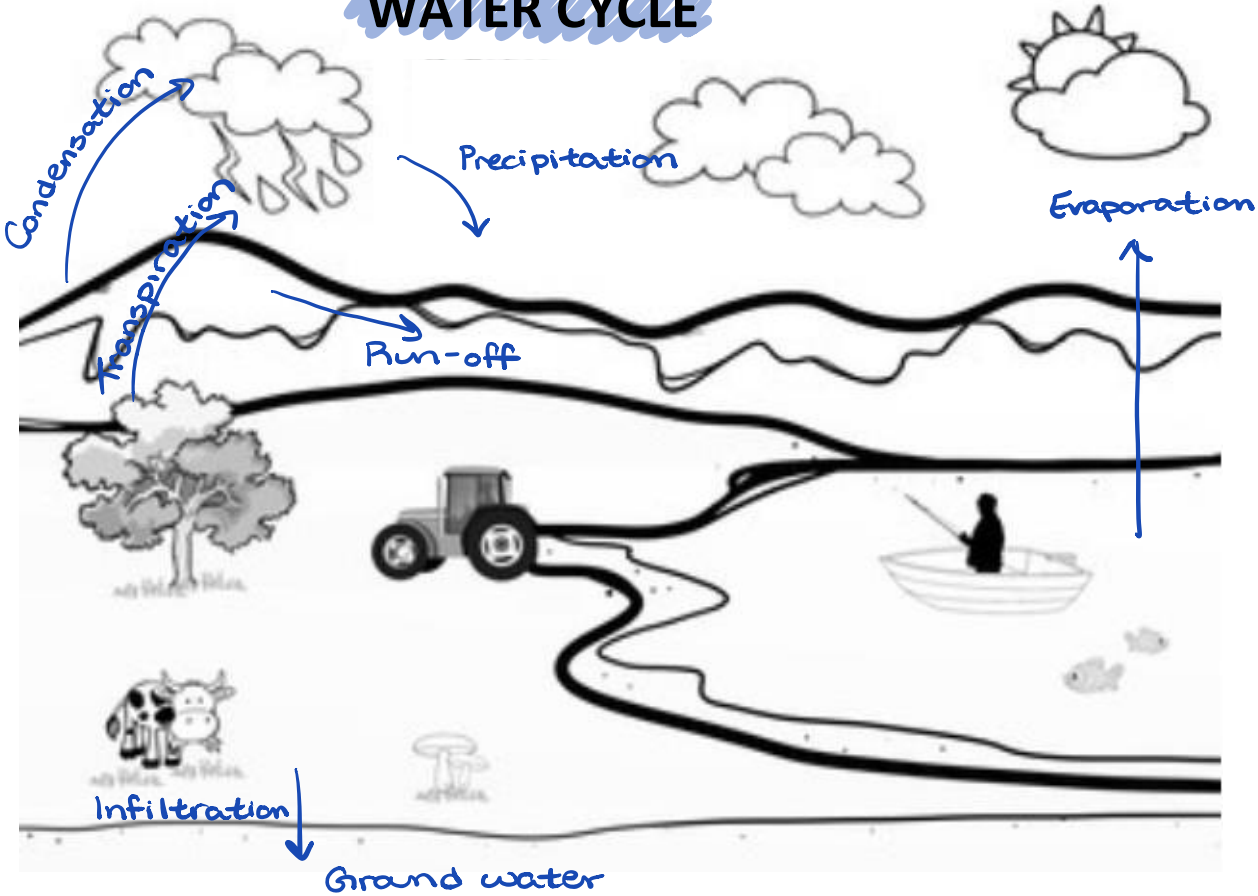

Water Cycle
- Condensation - Infiltration - Ground water - Transpiration - Evaporation - Precipitation - Run-off

CARBON CYCLE

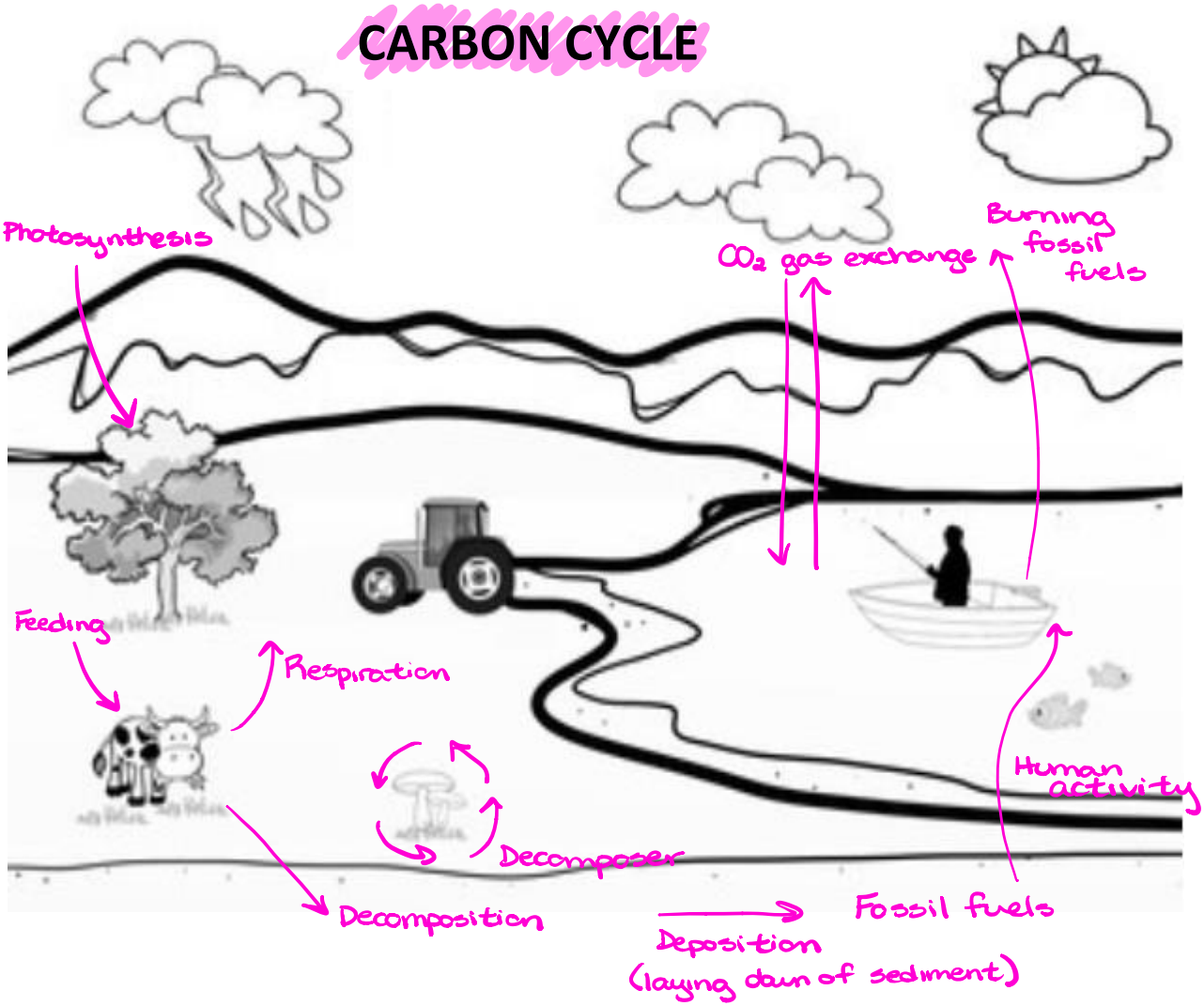

Carbon Cycle
- CO_2 gas exchange - Deposition - Respiration - Photosynthesis - Fossil fuels - Human activity - Burning fossil fuels - Feeding - Decomposer - Decomposition

PHOSPHORUS CYCLE

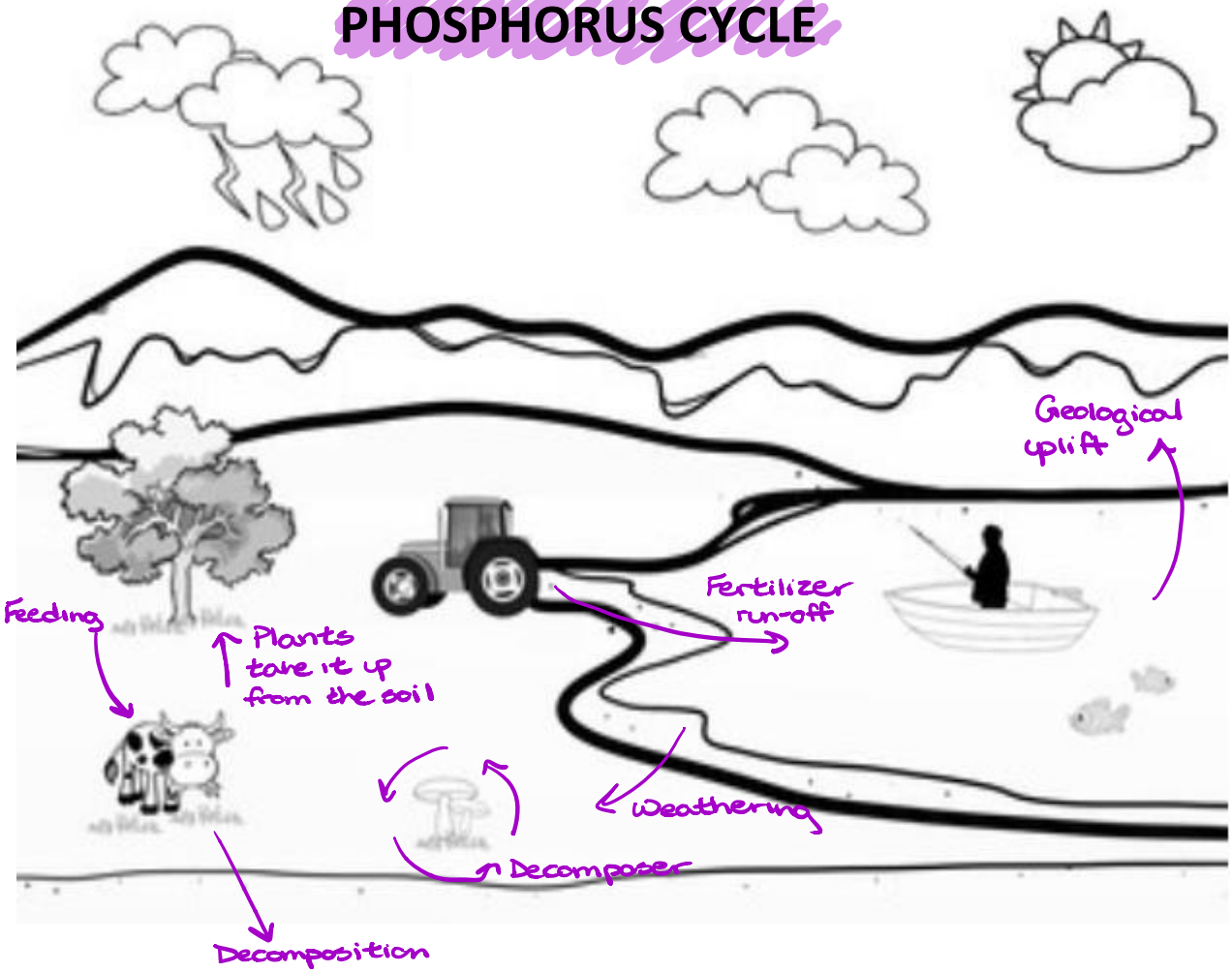

Phosphorus Cycle
- Weathering - Geological uplift - Plant uptake from soil - Fertilizer run-off - Feeding - Decomposer - Decomposition

NITROGEN CYCLE

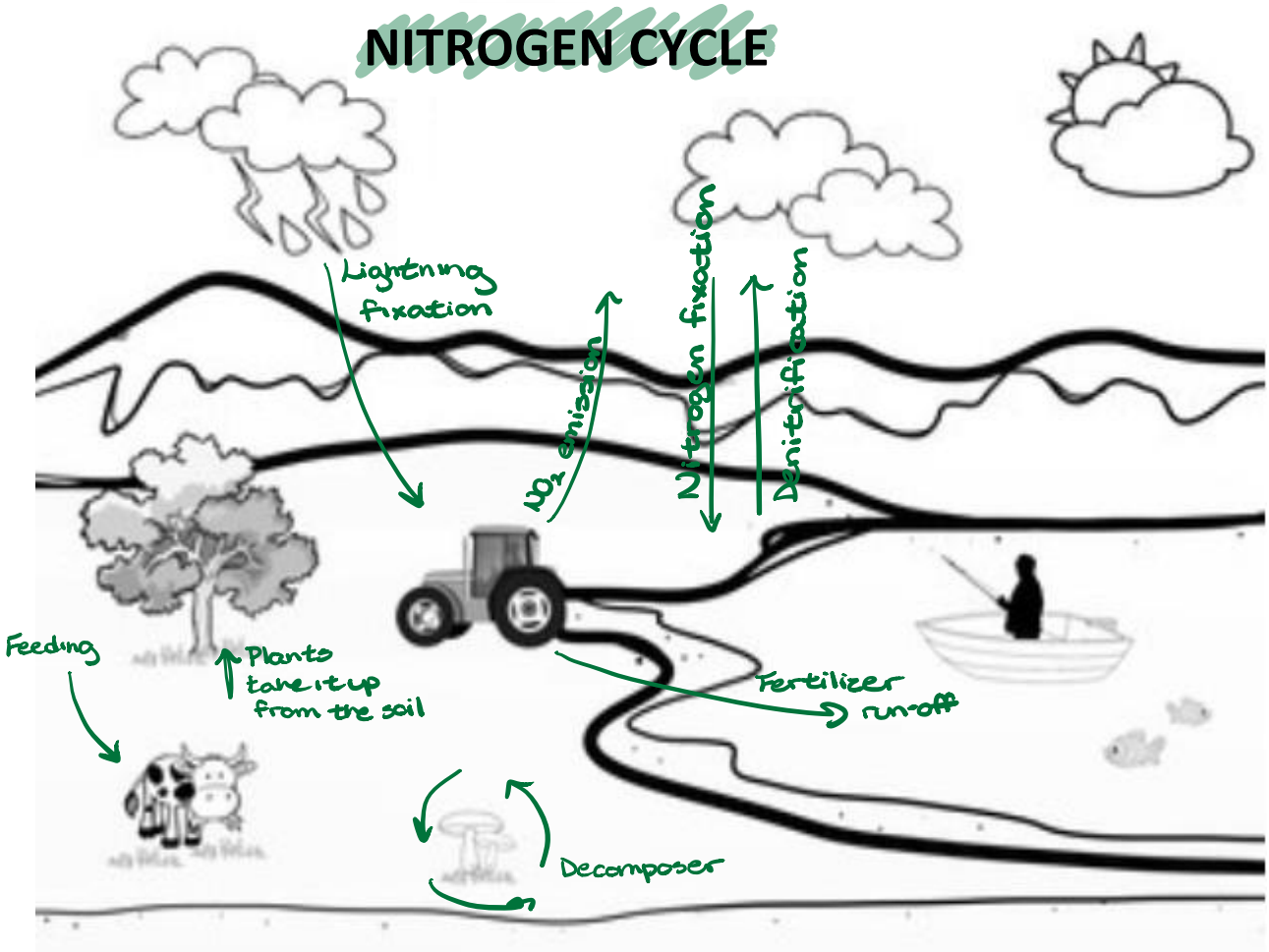

Nitrogen Cycle
- NO_2 emission - Nitrogen fixation - Denitrification - Lightning fixation - Plant uptake from soil - Fertilizer run-off - Feeding - Decomposer